PL – opakujeme geometrické útvary, číslo 3 .

1.

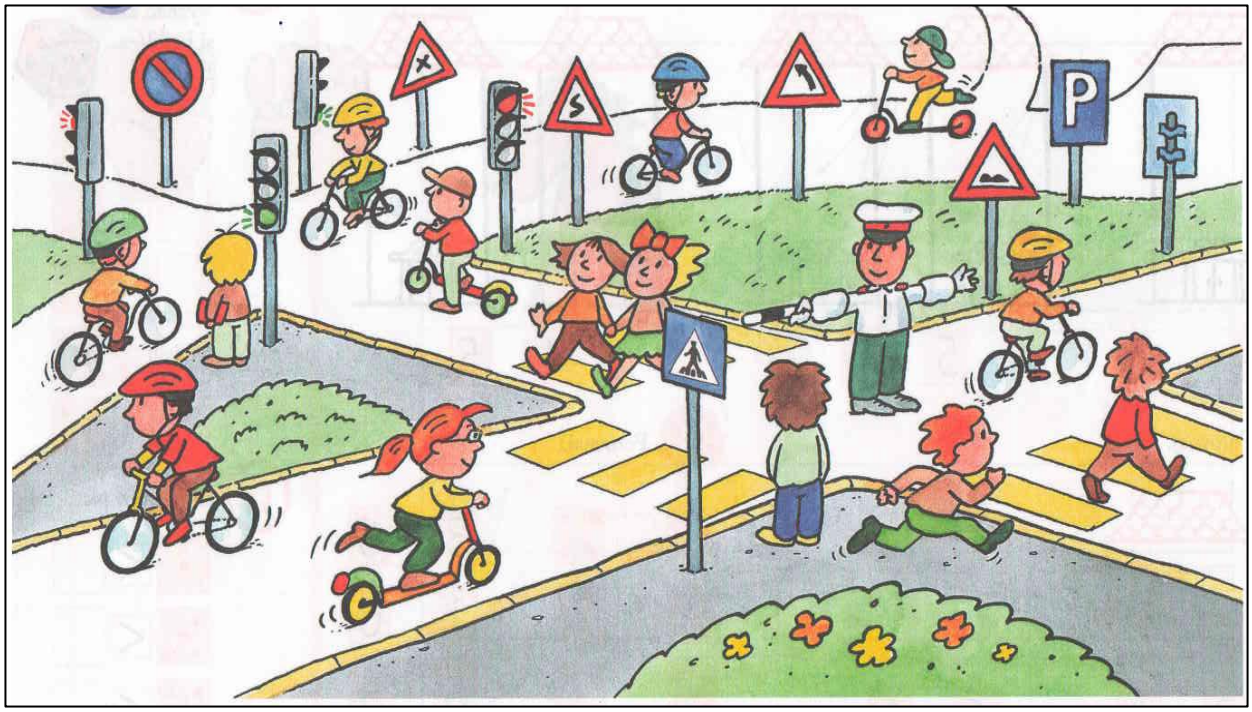

Pozoruj obrázok.

2.

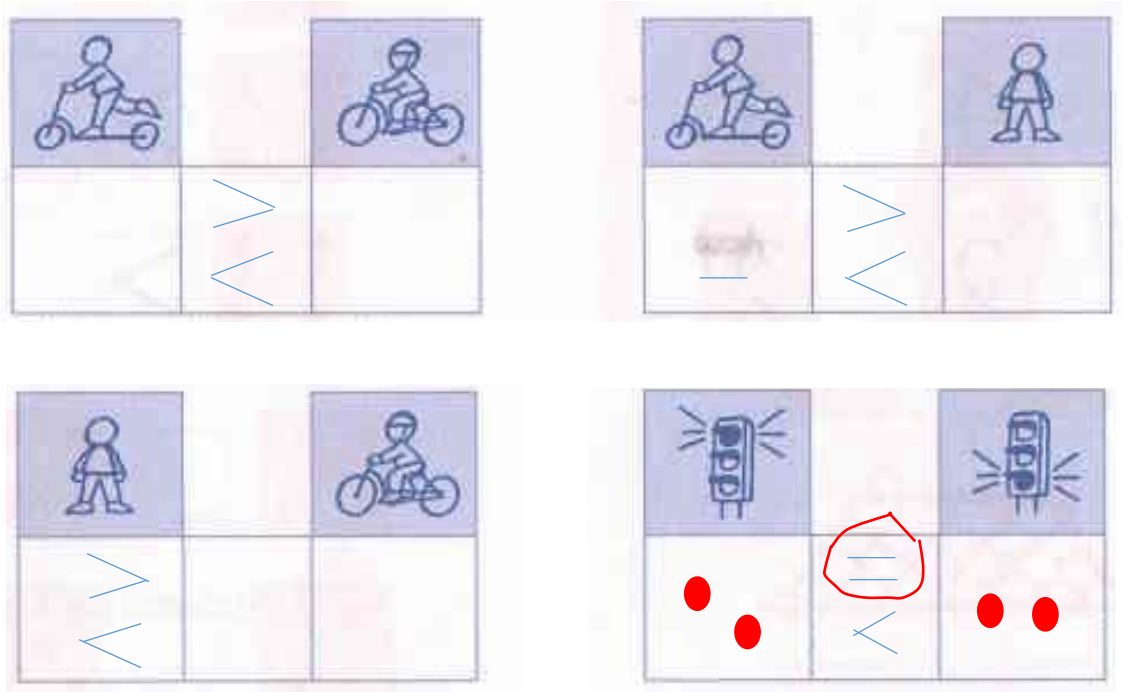

Zapíš počet bodkami a porovnaj.

3.Nakresli rovnakú dopravnú značku.

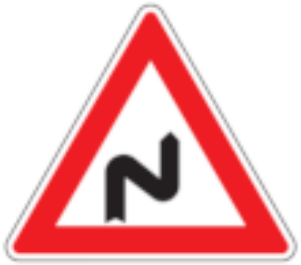	

4.

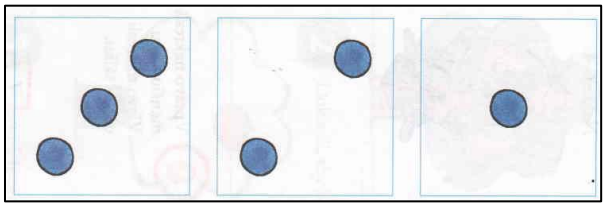

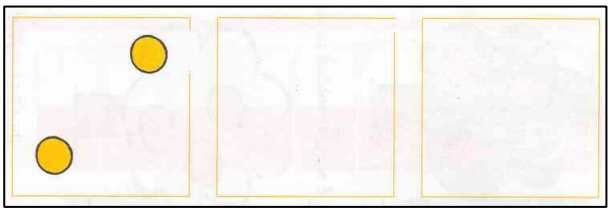

Dokresli karty, aby boli modrá a žltá sada rovnaká.

5.

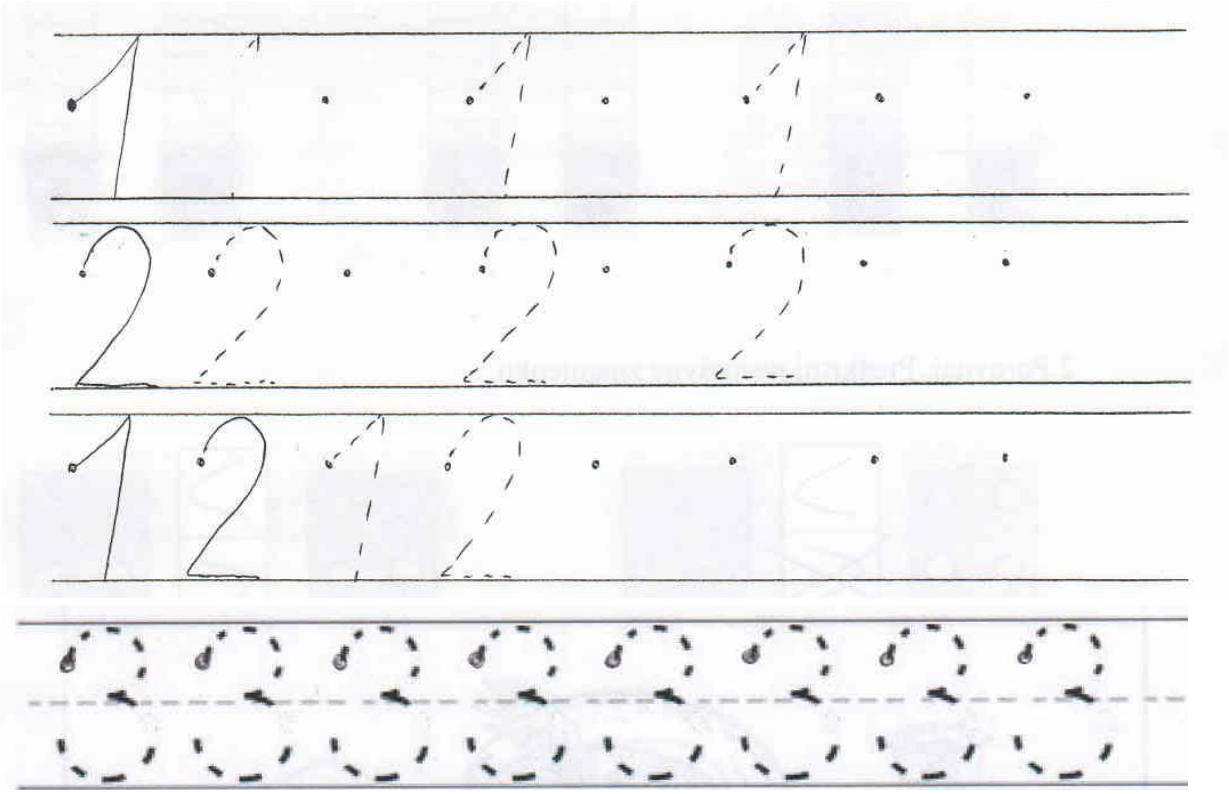

Precvič si písanie číslic.